This maths for class 2 worksheet will improve your subject concept and improve your grades.

Counting

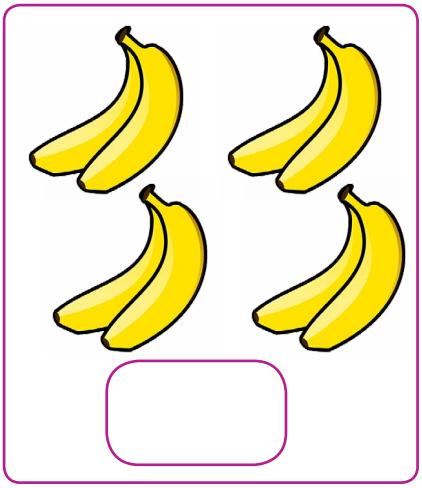

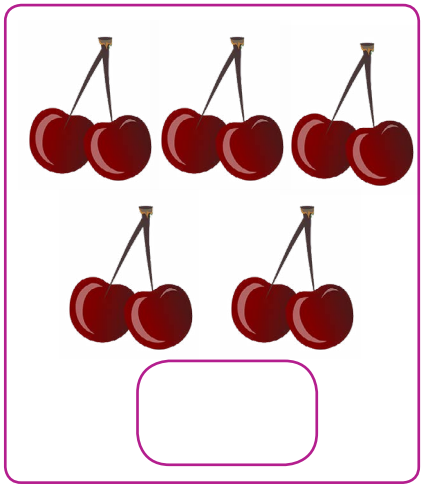

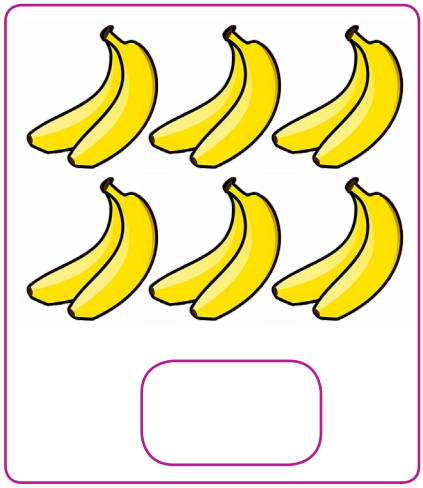

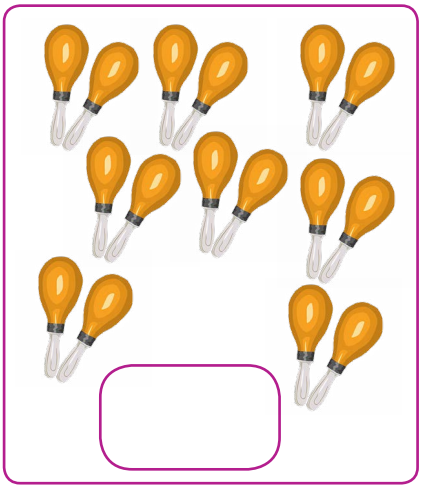

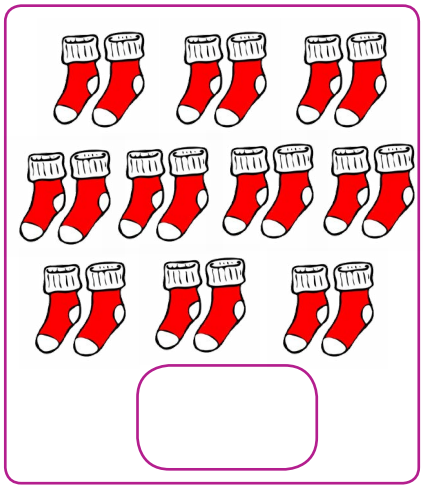

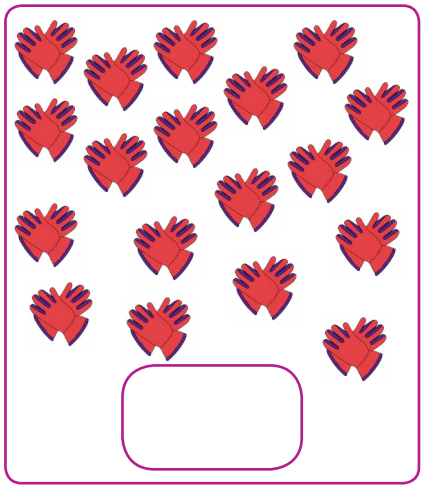

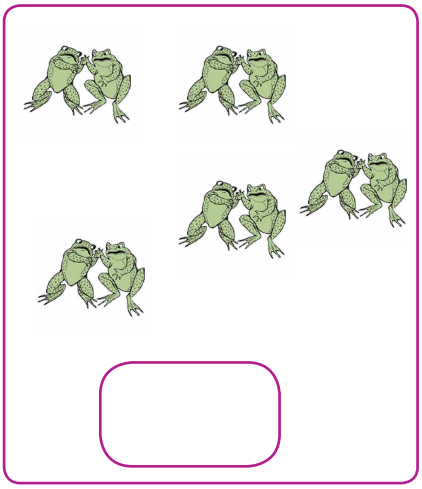

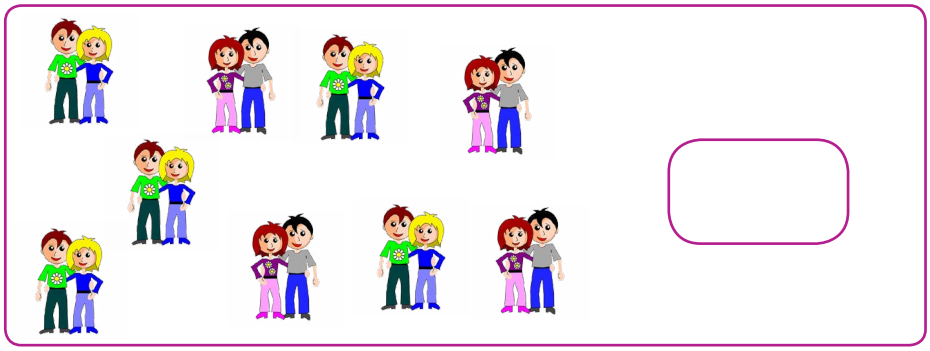

Count the number of groups in each picture and write below.

© Copyright 2017 BeeOne Media Pvt. Ltd. All Rights Reserved.

Subscribe **www.grade1to6.com**
for just **Rs. 100** a year
and access 6000 plus
Math and **English** Worksheets.