Naming Fractions of the Shaded area

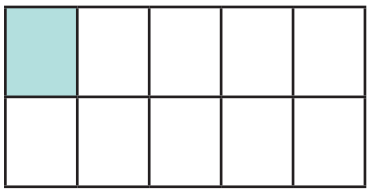

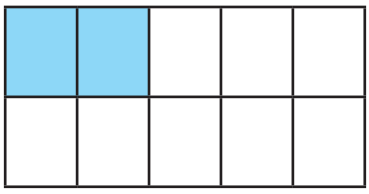

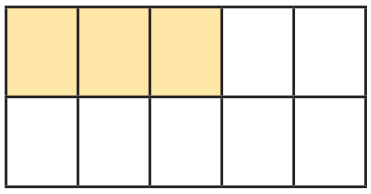

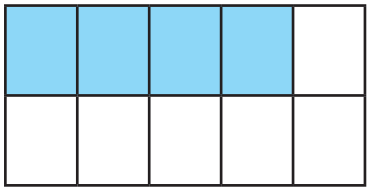

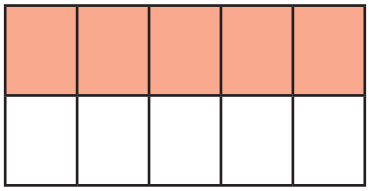

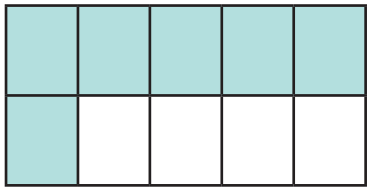

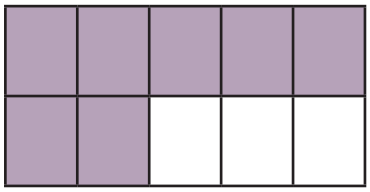

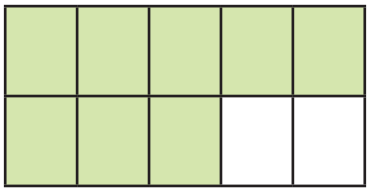

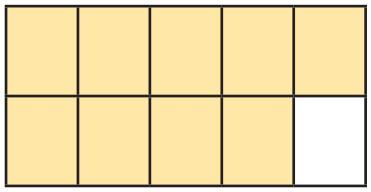

Look at the picture and write down the fraction it represents.

© Copyright 2017 BeeOne Media Pvt. Ltd.
All Rights Reserved.

Subscribe **www.grade1to6.com**
to access 6000 plus worksheets for
$25 / Rs 2000 a year only!