Data Handling

1.

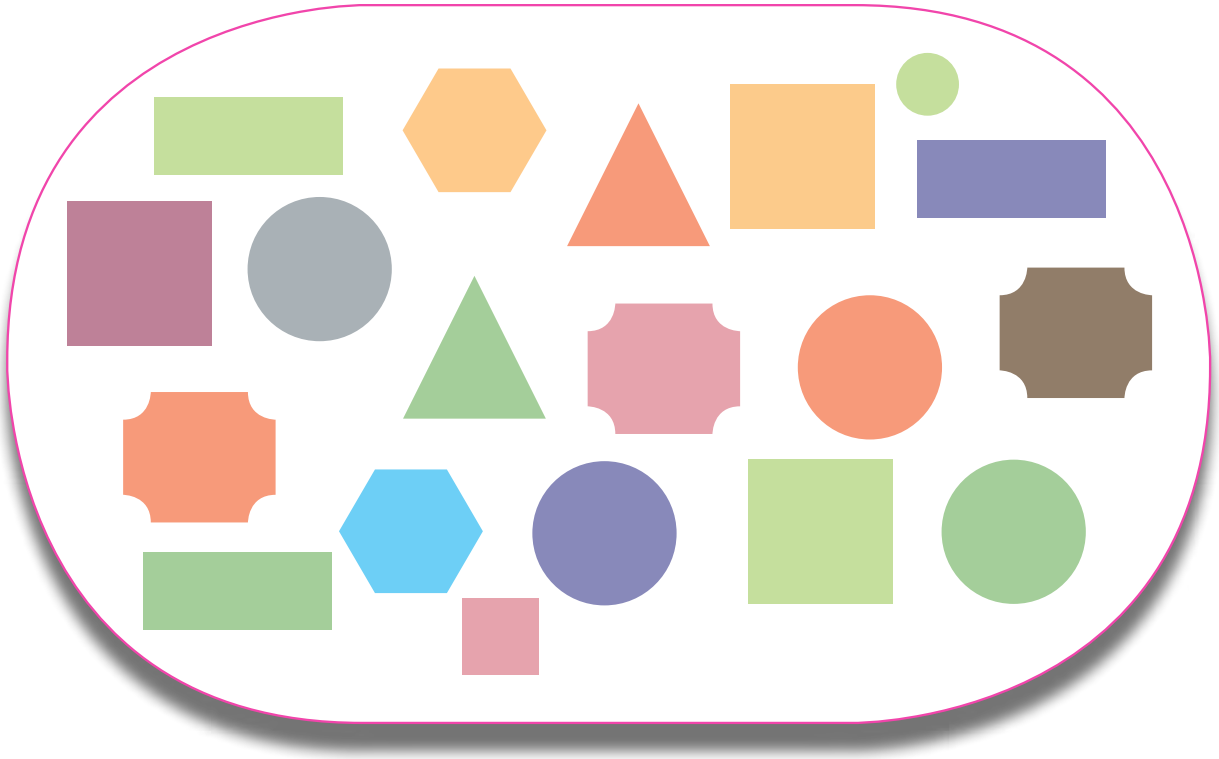

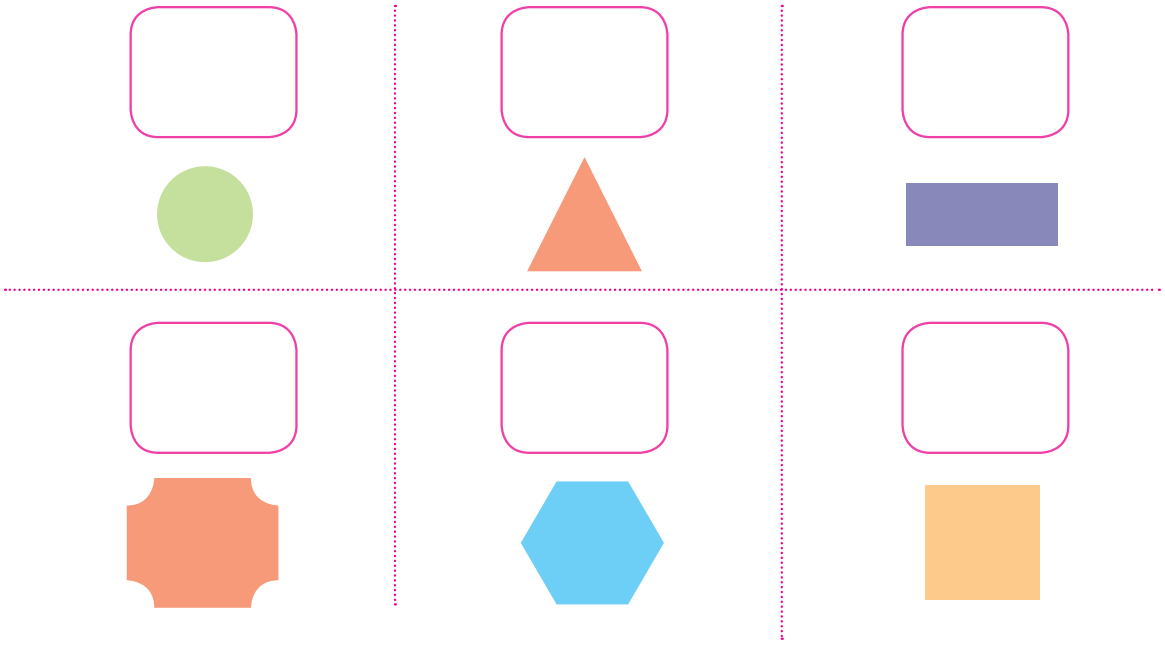

Count the number of each shape and write in the box:

© Copyright 2017 BeeOne Media Pvt. Ltd.
All Rights Reserved.

Subscribe **www.grade1to6.com**
to access 6000 plus worksheets for
$1.25 / Rs 100 a year only!