Representing a Fraction on a Number Line

Represent the fraction on the number line by marking it with "X".

a.

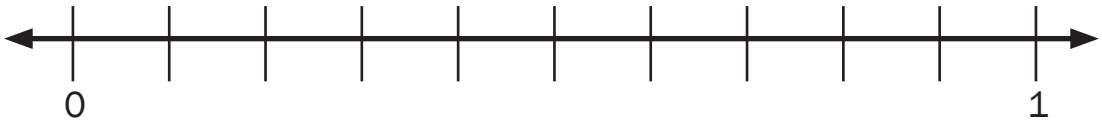

$\frac{2}{5}$

b.

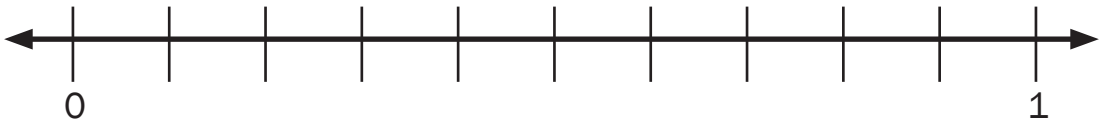

$\frac{3}{7}$

c.

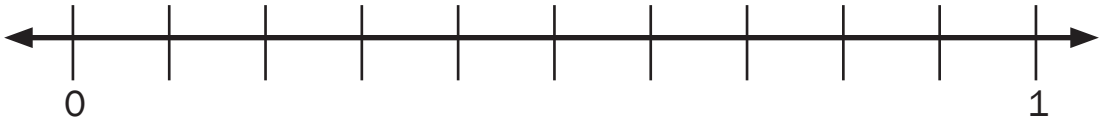

$\frac{5}{9}$

d.

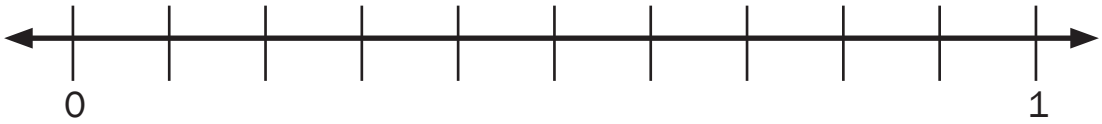

$\frac{2}{6}$

e.

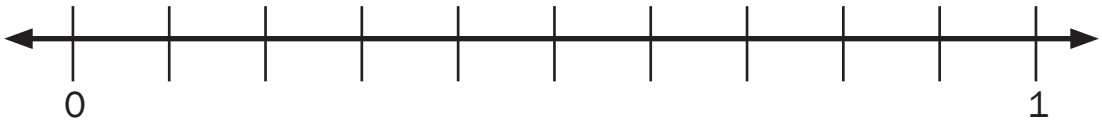

$\frac{4}{7}$

f.

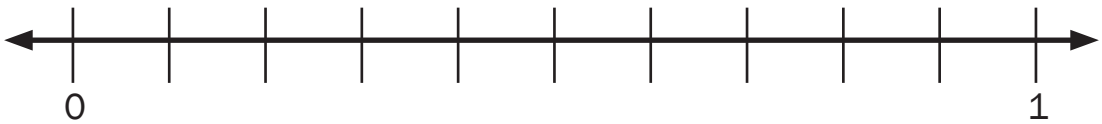

$\frac{1}{9}$

© Copyright 2017 BeeOne Media Pvt. Ltd.
All Rights Reserved.

Subscribe **www.grade1to6.com**
to access 6000 plus worksheets for
$25 / Rs 2000 a year only!