Grade 1
Math

Measure the length of the object

1.

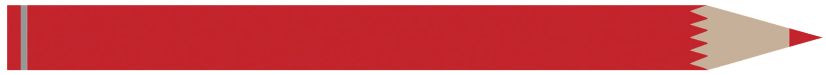

Measure the length of each pencil (in cm.) and write in the box.

4cm

1 2 3 4 5 6

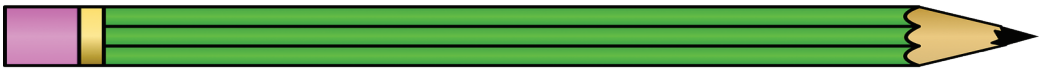

1 2 3 4 5 6

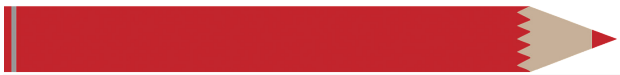

1 2 3 4 5 6

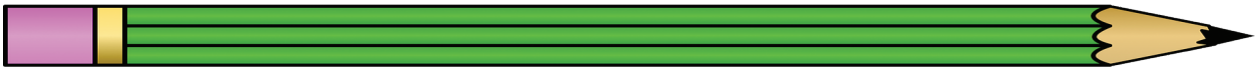

1 2 3 4 5 6

© Copyright 2017 BeeOne Media Pvt. Ltd. All Rights Reserved.

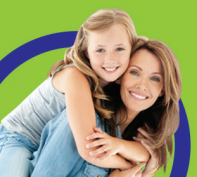

Maths & English
Worksheets / Workbooks
for PYP(IB), CBSE, NCERT, Common Core, KS1 and all International Curriculum.

Grade 1 to 6.com
Math & English Worksheets

Click here for Free Worksheets

Subscribe:
www.grade1to6.com
Unlimited access for a year
$25/INR 2000 only.