Grade 4
Maths

Improper Fractions

Write these fractions as Improper Fractions.

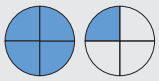

Example:-

Improper Fraction:

$= \frac{5}{4}$

a.

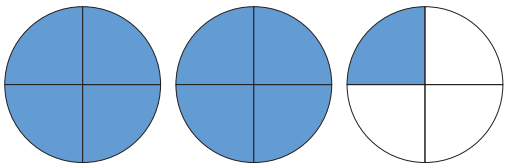

b.

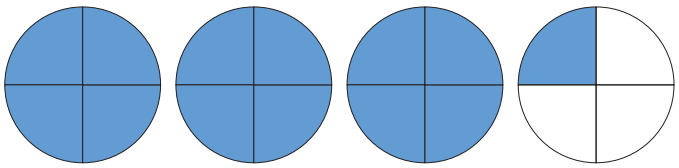

c.

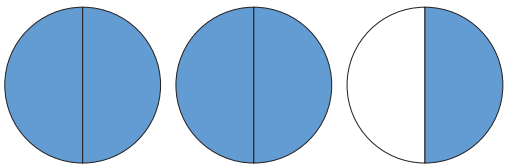

d.

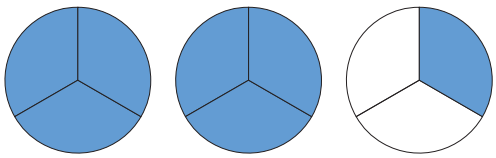

e.

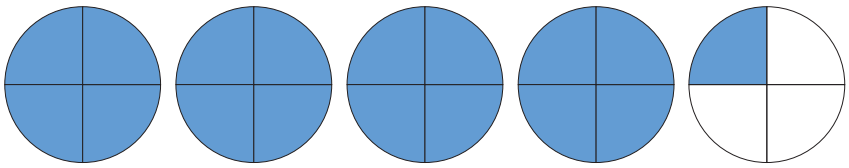

f.

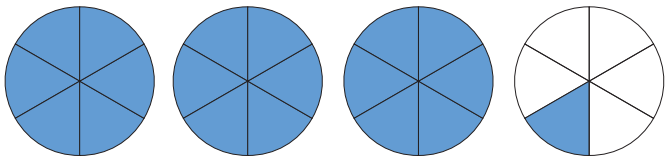

© Copyright 2017 BeeOne Media Pvt. Ltd. All Rights Reserved.

Grade 1 to 6.com
Math & English Worksheets

Maths & English
Worksheets / Workbooks
for PYP(IB), CBSE, NCERT, Common Core, KS1 and all International Curriculum.

Subscribe:
www.grade1to6.com
Unlimited access
for a year **$25/INR 2000** only.

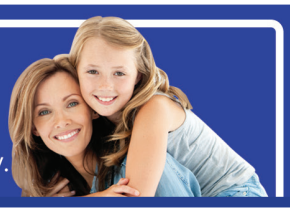