Representing Fractions

Write the fraction in **Word**, **Diagram**, **Number Line** & as a **Symbol** as shown.

Word	Diagram	Number line	Symbol
four tenths	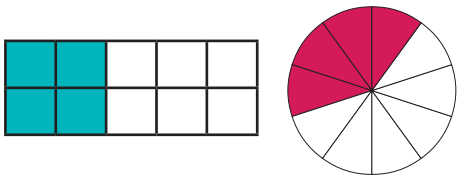	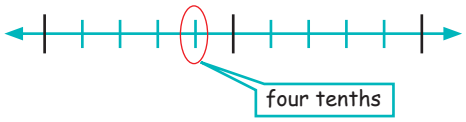	$\frac{4}{10}$

Word	Diagram	Number line	Symbol
	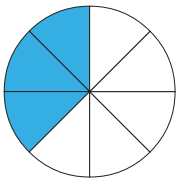		

Word	Diagram	Number line	Symbol
	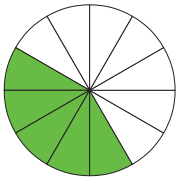		

Word	Diagram	Number line	Symbol
	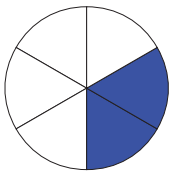		

© Copyright 2017 BeeOne Media Pvt. Ltd. All Rights Reserved.