Line

Tick (✓) the correct answer.

1. 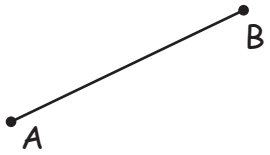

a. Ray AB ☐ b. Line AB ☐ c. Line Segment AB ☐

2. 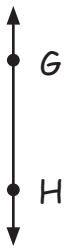

a. Ray GH ☐ b. Line GH ☐ c. Line Segment GH ☐

3. 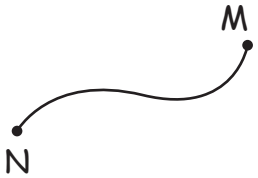

a. Ray MN ☐ b. Line MN ☐ c. Line Segment MN ☐

4. 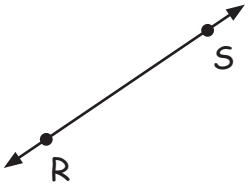

a. Ray RS ☐ b. Line RS ☐ c. Line Segment RS ☐

Answer the following.

1.

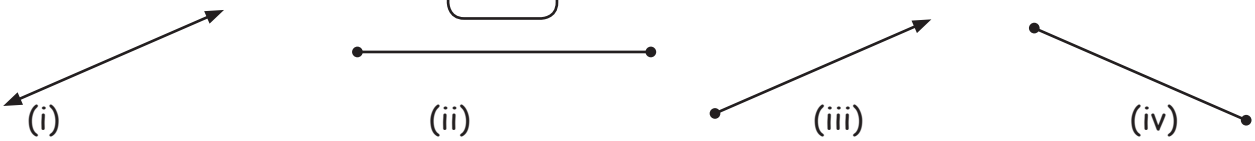

Find which one is line? ☐

2.

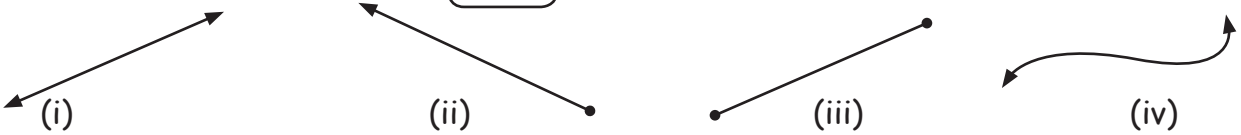

Find which one is ray? ☐

© Copyright 2017 BeeOne Media Pvt. Ltd. All Rights Reserved.

Grade 1 to 6.com
The Worksheet Specialists
Subscribe to access over 6,000 worksheets in www.grade1to6.com for just USD 25/ year